TAKS
Texas Assessment of Knowledge and Skills

SOCIAL STUDIES
Grade 8

2008 Released Items

1 The Fugitive Slave Act of 1850 affected slaves by —

A taking away their voting rights

B allowing them to escape to Canada legally

C authorizing the arrest of escaped slaves in states where slavery was illegal

D legalizing slavery throughout the United States

2 Unlike the Virginia colony, the Plymouth colony was established primarily by settlers who wanted to —

A expand the influence of the British government in the American colonies

B provide a port to serve the transatlantic slave trade

C practice their religion without interference from the Church of England

D cultivate tobacco to sell to Great Britain

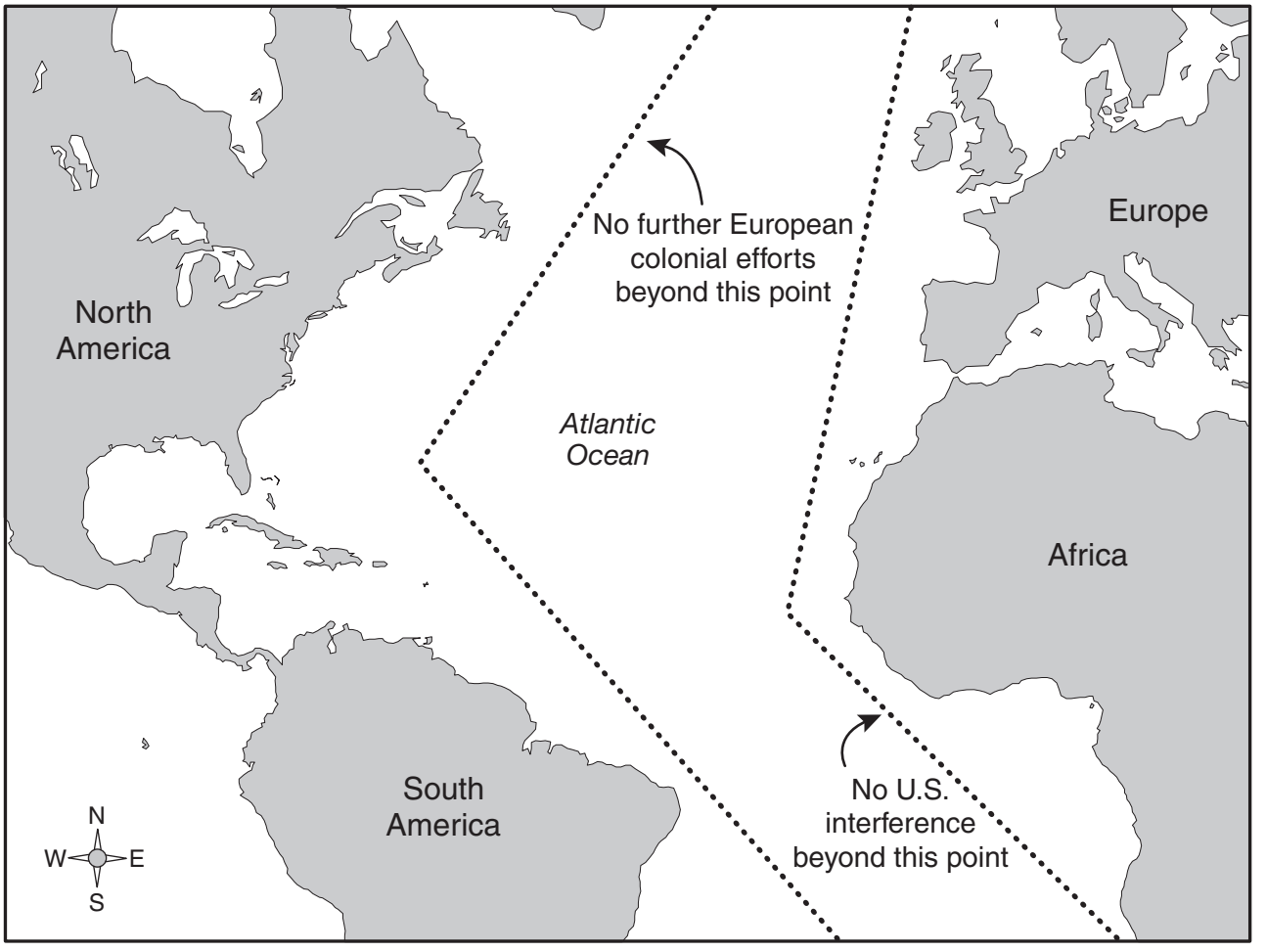

Use the map and your knowledge of social studies to answer the following question.

Effects of U.S. Government Policy

3 This map shows principles included in —

A Jay's Treaty

B the Monroe Doctrine

C Pinckney's Treaty

D the Great Compromise

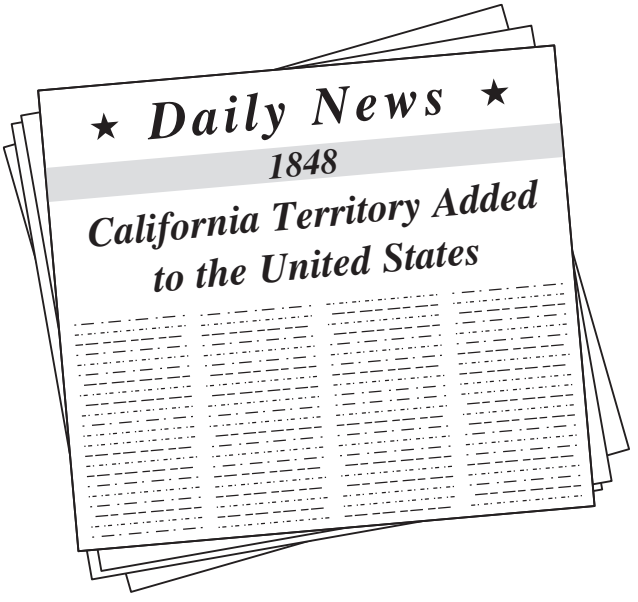

Use the headline and your knowledge of social studies to answer the following question.

4 Which of the following led directly to the headline shown above?

A The signing of the Oregon Treaty

B The Louisiana Purchase by the United States

C The signing of the Treaty of Ghent

D U.S. victory in the Mexican War

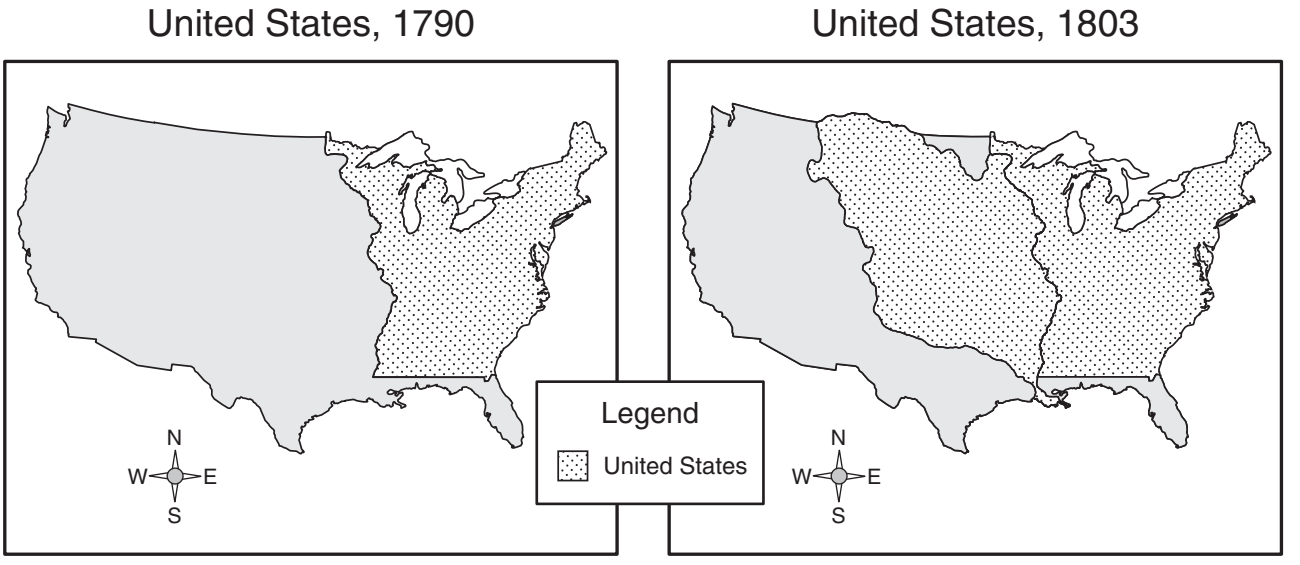

Use the maps and your knowledge of social studies to answer the following question.

1 What caused the change in U.S. boundaries shown above?

A A treaty with the Creek and the Cherokee

B The purchase of territory from France

C A victory following war with Spain

D The western explorations of Zebulon Pike

2 The early English colonists of North America settled near rivers, which provided resources and —

A a source of transportation

B power for factories

C a shield from wild animals

D a natural boundary for territories

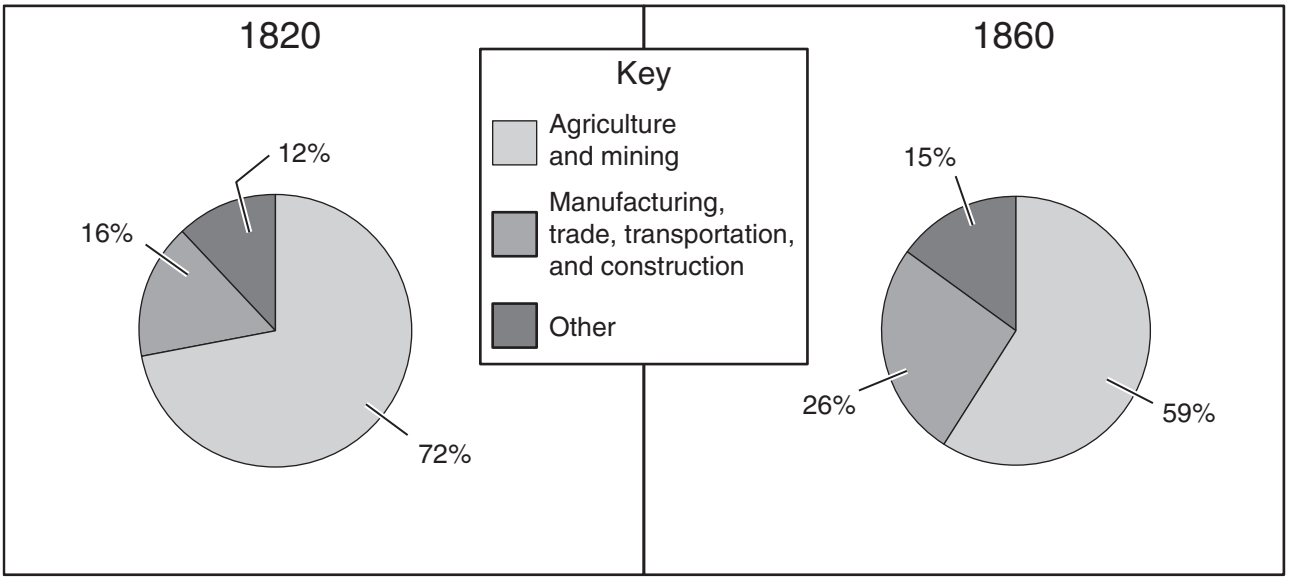

Use the graphs and your knowledge of social studies to answer the following question.

Occupational Distribution in the United States, 1820 and 1860

Source: U.S. Census Bureau

3 Which statement is best supported by the information in the 1820 and 1860 graphs?

A The nation became more industrialized.

B Immigrants received free western land.

C The South increased trade with foreign nations.

D Consumers bought fewer products.

Use the information in the box and your knowledge of social studies to answer the following question.

- Located at the mouth of the Mississippi River
- Was the scene of an important battle in the War of 1812
- Became the largest port for exports during the 1830s and 1840s
- Captured by the Union army during the Civil War

4 The information given in the box above best describes which U.S. city?

A New York

B Charlestown

C Boston

D New Orleans

1 During the 1800s immigrants from China provided critical labor in —

A steel mills in the East

B cotton plantations in the South

C textile mills in the North

D railroad construction in the West

Use the quotations and your knowledge of social studies to answer the following question.

If the first woman . . . ever made was strong enough to turn the world upside down all alone, together women ought to be able to turn it right-side up again.

—*Sojourner Truth*

The best protector any woman can have . . . is courage; this she must get by her own experience, and experience comes by exposure . . . she must be taught to look forward to a life of self-dependence, and early prepare herself for some trade or profession.

—*Elizabeth Cady Stanton*

2 Which of these would be the best title for the pair of quotations above?

A Historical Development of the Abolition Movement

B Expressions of Political Candidates

C Economic Contributions of the Women's Rights Movement

D Voices from the Women's Rights Movement

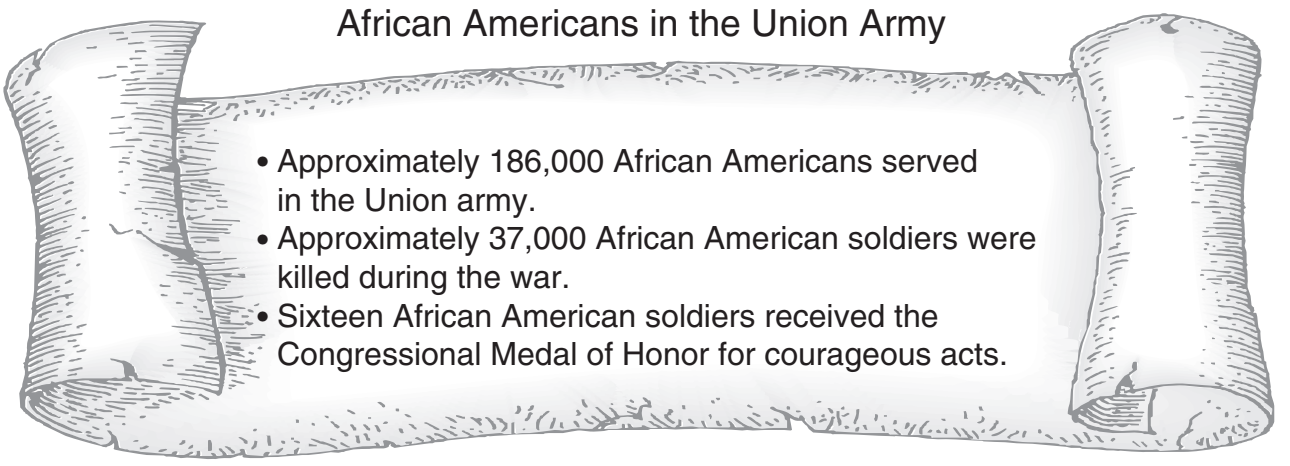

Use the information and your knowledge of social studies to answer the following question.

3 The information above demonstrates that during the Civil War, African Americans —

A served as volunteer laborers in factories

B made significant contributions to help preserve the Union

C received the same pay as white soldiers for service in the military

D served in integrated units in the Union army

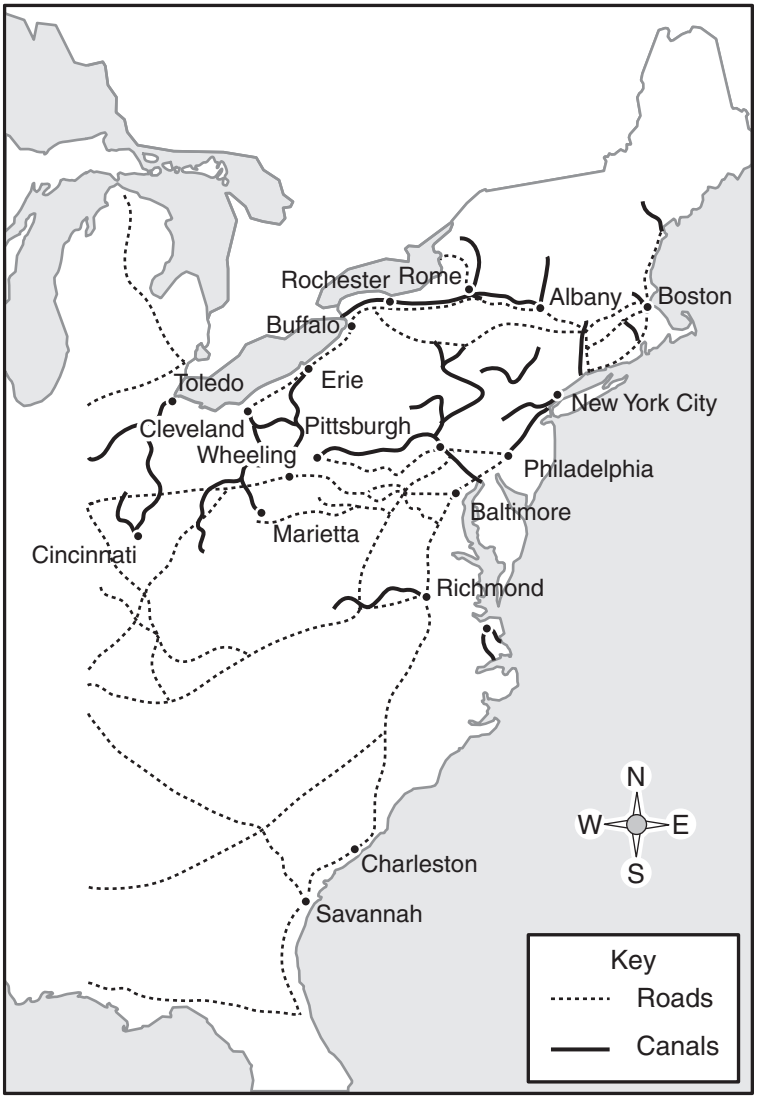

Use the map and your knowledge of social studies to answer the following question.

Roads and Canals, 1820–1850

4 One effect of the development shown on the map above was to —

A slow population growth in northeastern cities

B allow western settlers to get farm products to markets

C increase taxes on imported goods

D prevent immigrants from obtaining employment

Use the information in the box and your knowledge of social studies to answer the following question.

- Article I — declares that legislative authority be given to Congress
- Article II — declares that executive authority be given to the president
- Article III — declares that judicial authority be given to a supreme court

1 The first three articles of the U.S. Constitution reflect the principle of —

A separation of powers

B individual rights

C popular sovereignty

D federalism

Use the diagram and your knowledge of social studies to answer the following question.

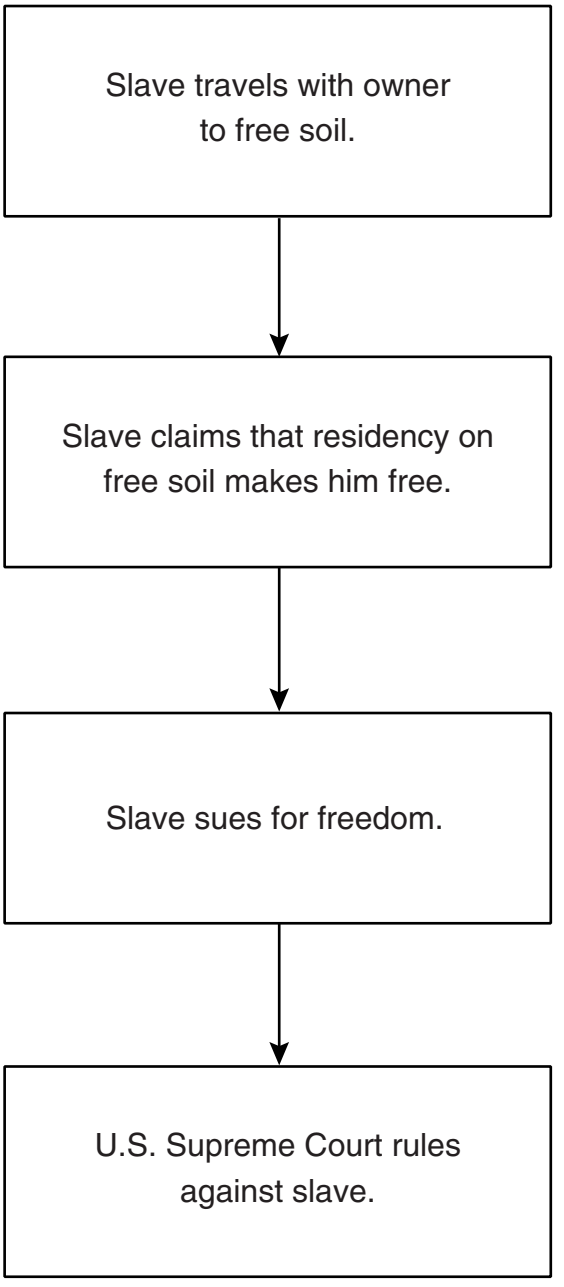

2 The diagram above describes the sequence of events related to —

A *Dred Scott* v. *Sandford* (1857)

B the suffrage movement

C *Marbury* v. *Madison* (1803)

D the Nullification Crisis

3 One of the issues that led to the Civil War was whether final authority to interpret the U.S. Constitution belonged to the —

A states or the territories

B Supreme Court or Congress

C national government or the states

D Supreme Court or the president

4 The Mayflower Compact was important because it —

A declared American independence from the British government

B established an alliance between the American colonists and Native Americans

C was the first written expression of self-rule in colonial America

D granted economic freedom in the colonies and overturned British trade laws

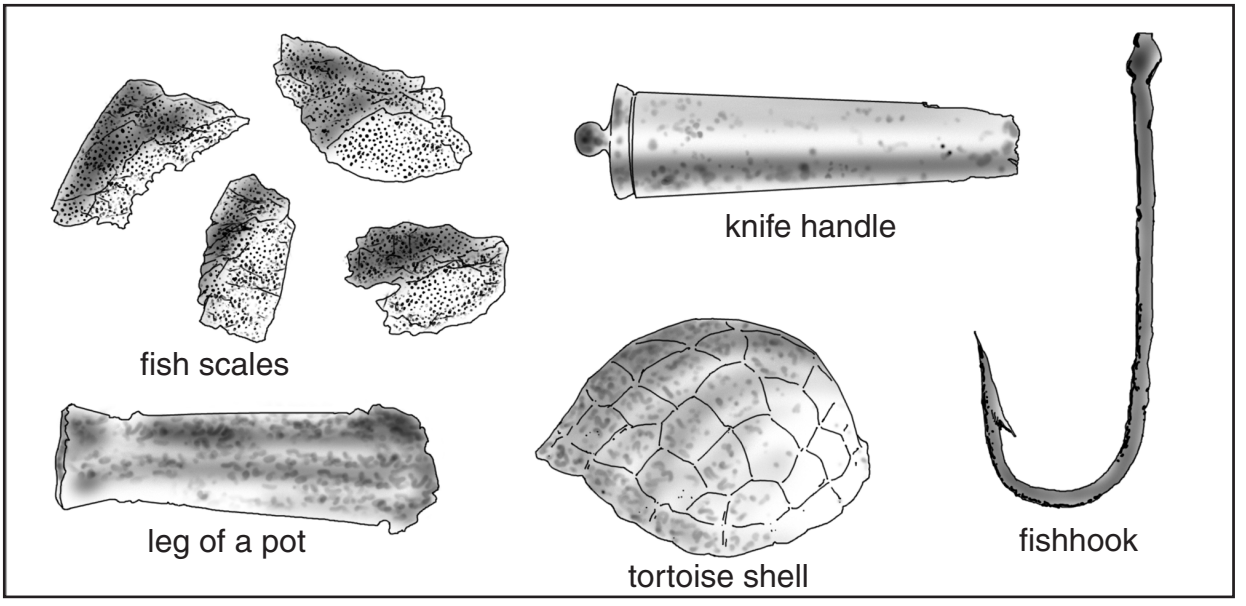

Use the illustration and your knowledge of social studies to answer the following question.

Artifacts of a 17th-Century Colonial Village

Source: *Food in Colonial Jamestown* by the University of Wisconsin, Whitewater. Reprinted with permission of the author. All rights reserved.

1 Which of the following is the most likely reason for a historian's interest in these artifacts?

A To understand daily life in early colonial America

B To determine the length of the voyage from England

C To understand the reason colonists came to America

D To determine the number of American settlers

Use the excerpt and your knowledge of social studies to answer the following question.

> I know no North, no South, no East, no West. . . .
>
> — *Henry Clay, Congressional debate on the Compromise of 1850*

2 This quotation demonstrates Clay's commitment to —

A education

B unity

C slavery

D expansion

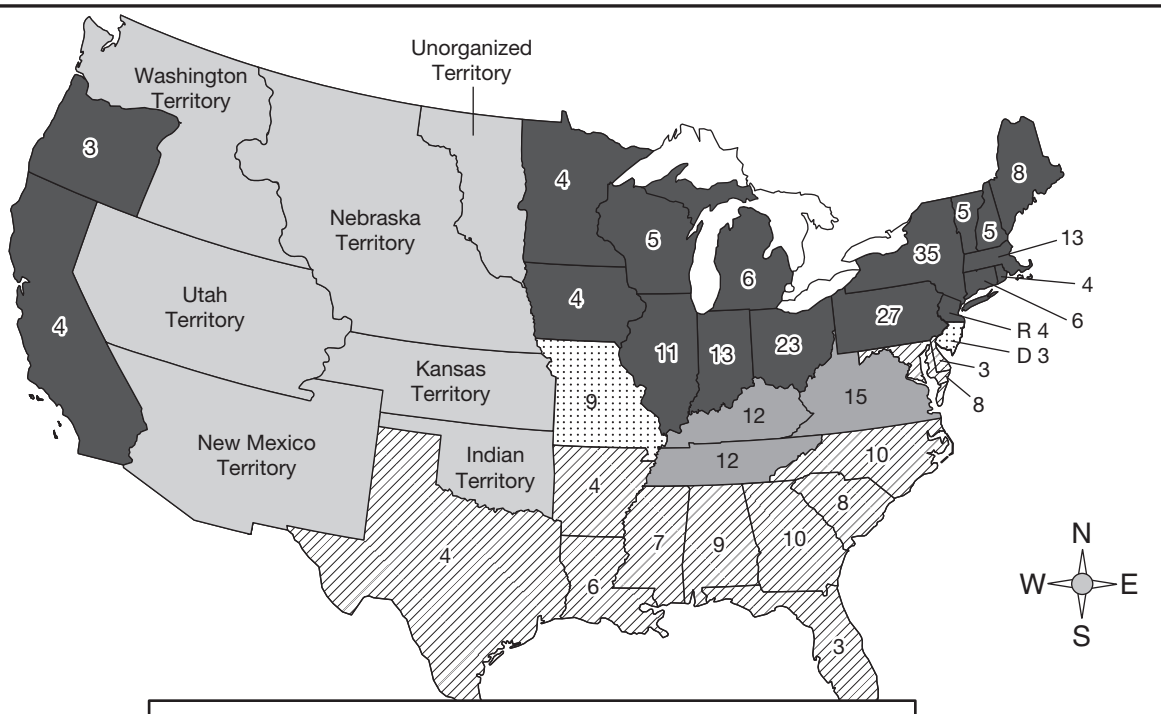

Use the map and your knowledge of social studies to answer the following question.

Election of 1860

Key

	Electoral Vote	Popular Vote	Percentage of Popular Vote
Republican Abraham Lincoln	180	1,865,593	39.8
Democratic, Southern John C. Breckinridge	72	848,356	18.1
Democratic, Northern Stephen A. Douglas	12	1,382,713	29.5
Constitutional Union John Bell	39	592,906	12.6
Divided			

3 What is the best conclusion about the 1860 election that can be drawn from the map above?

A Many southerners voted for the Republican candidate.

B The electoral votes were divided along sectional lines.

C Many northerners voted for Stephen A. Douglas.

D The electoral votes of the western coastal states were divided among the candidates.

Use the excerpt and your knowledge of social studies to answer the following question.

> A colonist cannot make a button, a horseshoe, nor a hobnail, but . . . Britain shall bawl and squall that . . . [he is] injured, cheated, and robbed by the rascally American republicans.
>
> — The Boston Gazette, *1765*

4 The excerpt above shows the growing pre-Revolutionary bias of some American colonists against —

A economic controls by Great Britain

B the presence of British troops

C self-government in the colonies

D settlements on the western frontier

Item Number	Student Expectation	Correct Answer
OBJECTIVE 1		
1	8.7 (B)	C
2	8.2 (B)	C
3	8.5 (E)	B
4	8.6 (D)	D
OBJECTIVE 2		
1	8.6 (E)	B
2	8.12 (A)	A
3	8.10 (B)	A
4	8.11 (A)	D
OBJECTIVE 3		
1	8.24 (D)	D
2	8.25 (B)	D
3	8.24 (D)	B
4	8.28 (B)	B
OBJECTIVE 4		
1	8.16 (D)	A
2	8.19 (B)	A
3	8.18 (B)	C
4	8.3 (B)	C
OBJECTIVE 5		
1	8.30 (A)	A
2	8.30 (D)	B
3	8.30 (B)	B
4	8.30 (F)	A